Making equal groups

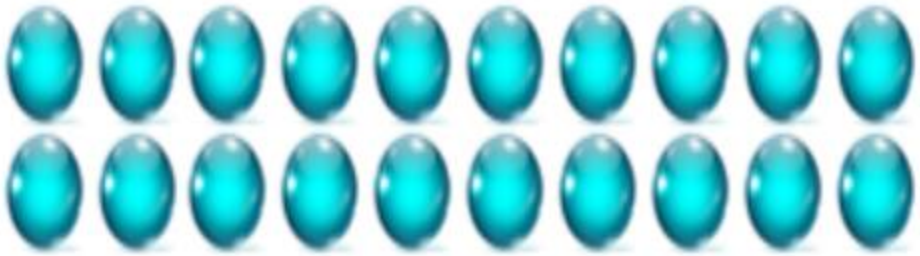

There are _____ marbles.

I can make _____ equal groups of 4.

Remember equal groups means they all have to have exactly the same amount

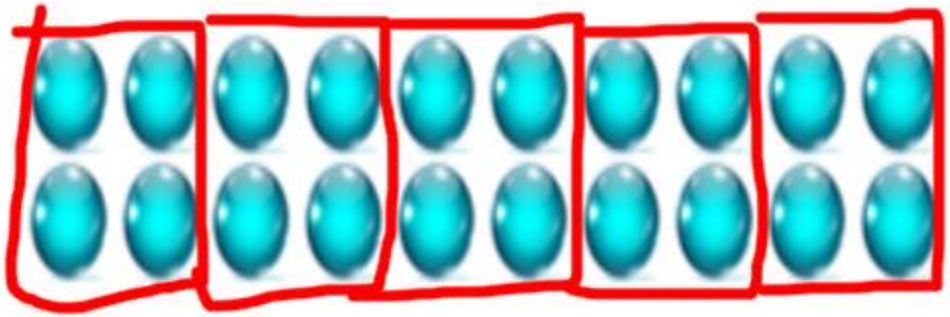

There are 20 marbles.

I can make 5 equal groups of 4.

Have a go at the questions below.

There are 12 marbles. How many equal groups of 2 can you make? _____

There are 12 marbles. How many equal groups of 3 can you make? _____

There are 12 marbles. How many equal groups of 2 can you make? 6

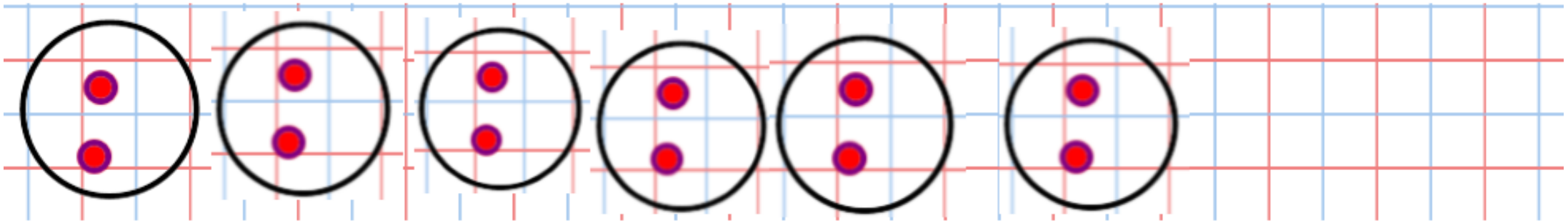

There are 12 marbles. How many equal groups of 3 can you make? 4

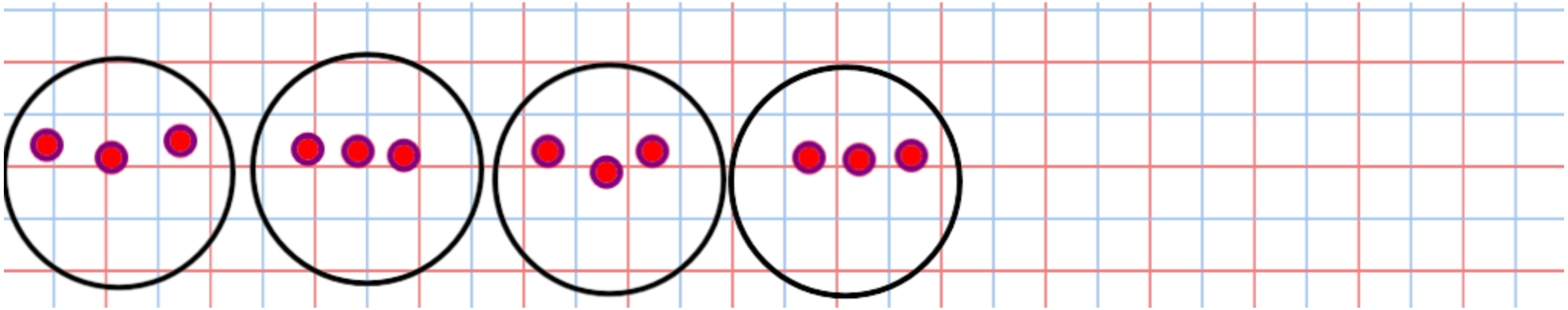

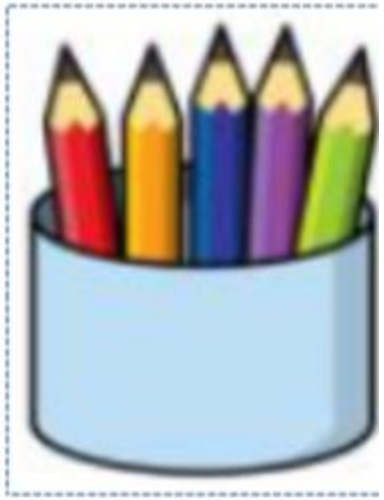

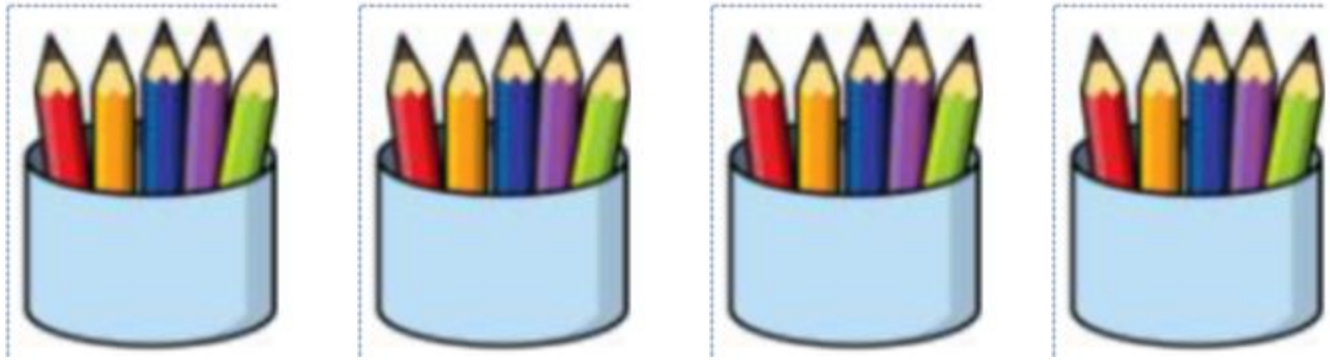

Krystal has got 20 pencils.

She puts 5 pencils in each pot.

How many pots does she need?

That's right she would need 4 pots.

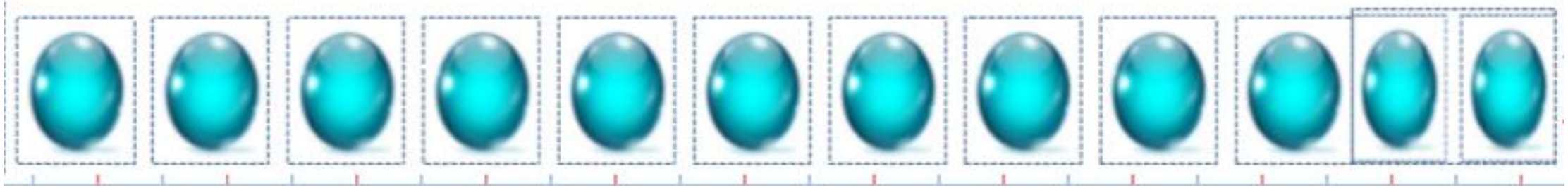

Zayne has got 12 marbles. He thinks he can split them into equal groups of 2.

Do you agree?
Can you explain your answer.

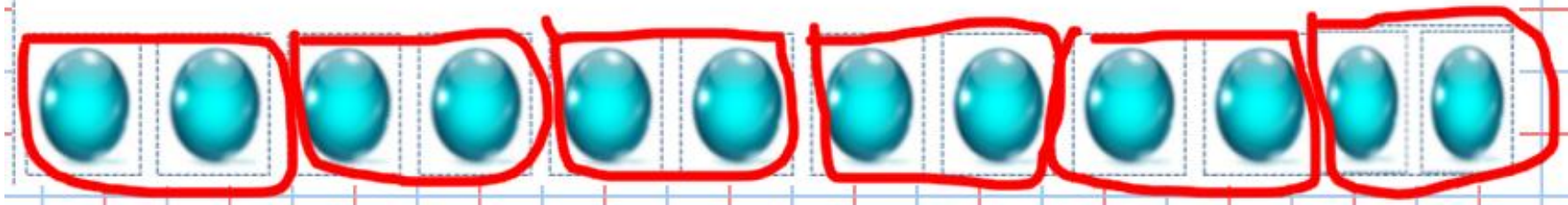

Zayne has got 12 marbles. He thinks he can split them into equal groups of 2.

Do you agree?
Can you explain your answer.

Answer

Yes, he can make them into equal groups of 2. he will have 6 equal groups of 2.